NAME:

- In the box, identify the scale of the map. Choose from:

Local **National** **International** **Global**

Map of Europe

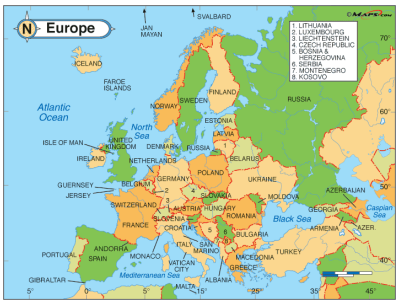

Street Map

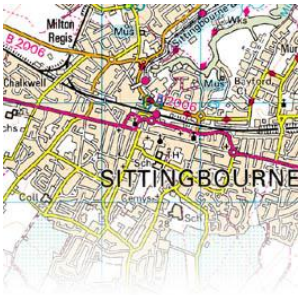

Map of UK

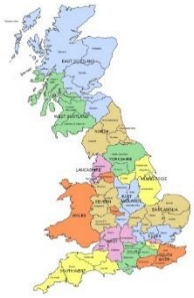

World Map

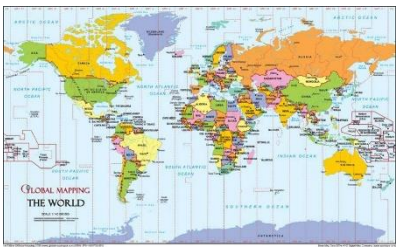

B1. I can name and locate the countries in the British Isles

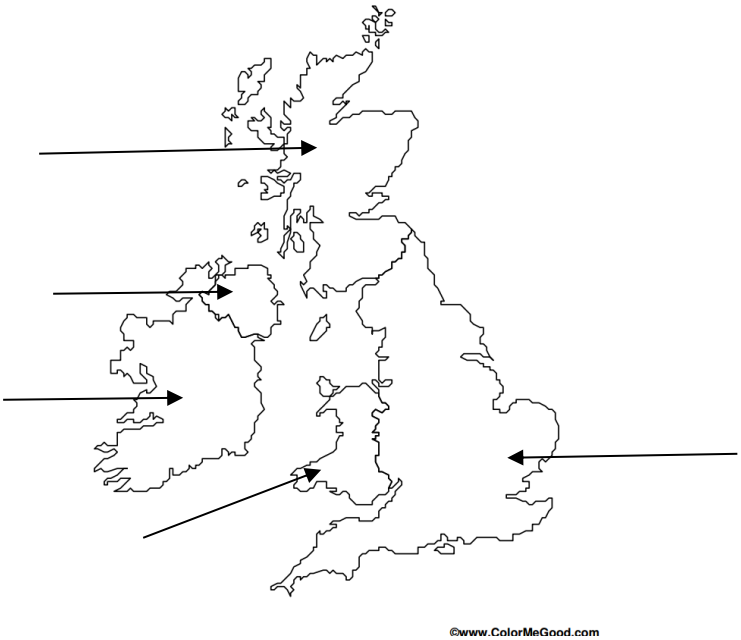

- Using an atlas locate England on the national scale map – colour it in red and label it.
- Label the other countries in the United Kingdom

- Label London on the map
- Label Staffordshire on the map

B2. I can name and locate the 7 continents

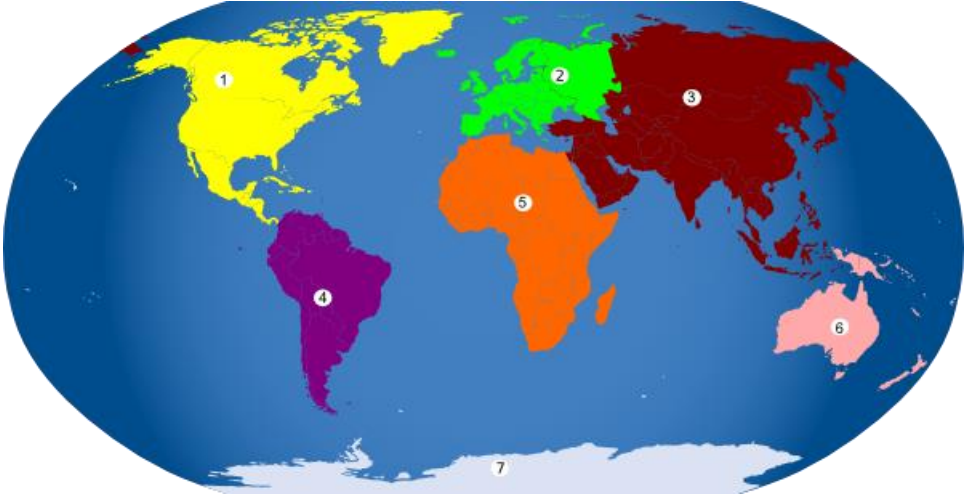

Name the seven continents:

1.

2.

3.

4.

5.

6.

7.

B3. I can name and locate the 5 oceans

Name the five oceans:

1.

2.

3.

4.

5.

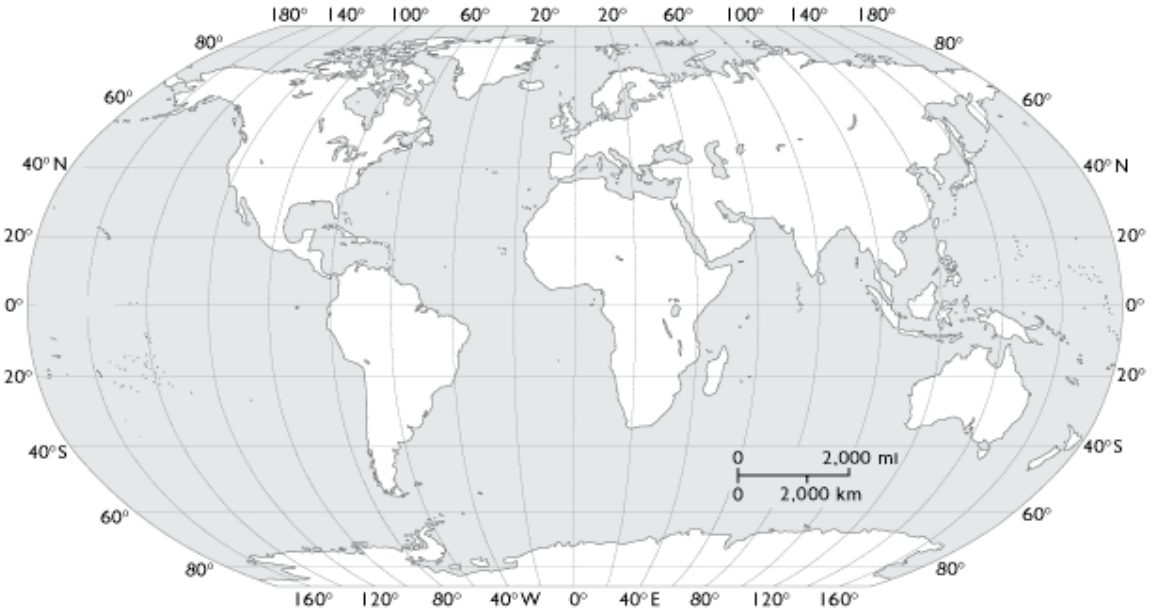

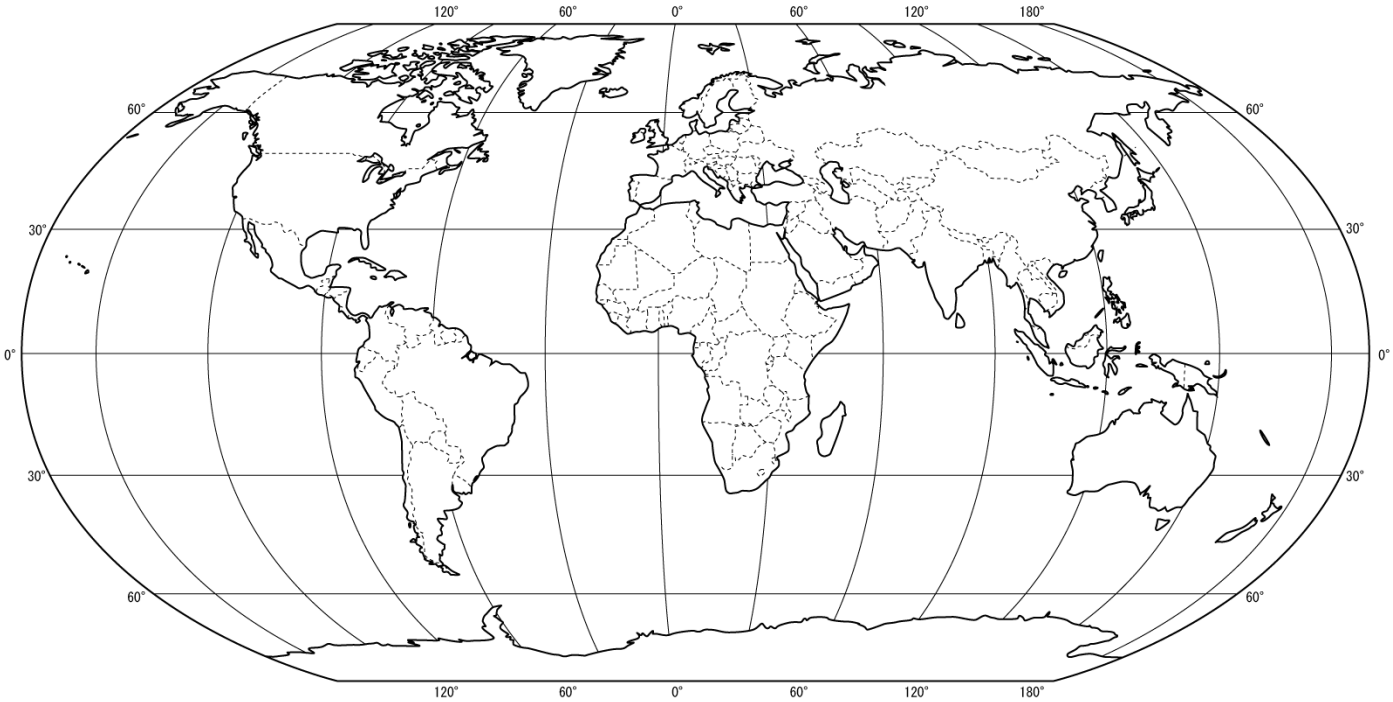

Draw the following lines of latitude on the map below.

Equator at 0° Tropic of Cancer 23.5° North Tropic of Capricorn 23.5° South

Can you locate the Arctic Circle (66.5°) and the Antarctica Circle (66.5°).

- Complete the map without using an atlas – label the continents and the oceans.

B4. I can name and locate the countries in Europe

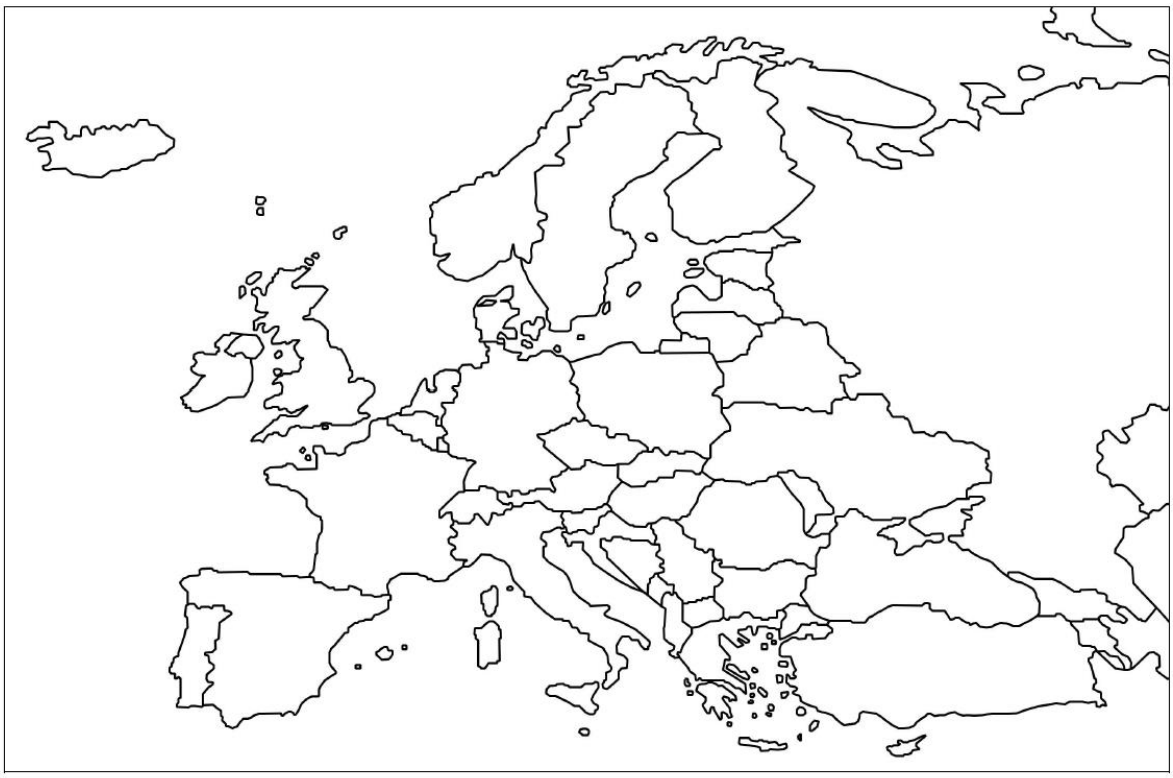

- Number each country and write the names in a key on a separate piece of paper.

Europe

This free worksheet was downloaded from www.worksheetswarehouse.com © Worksheets Warehouse 2013 All Rights Reserved

B5. I can locate these key countries on a world map –USA, Canada, Russia, Singapore, China, India, Brazil, Kenya, Indonesia, Nepal, Pakistan and Bangladesh.

- On the map, colour in and label the countries named in B5. See the example for how you should present your labels.

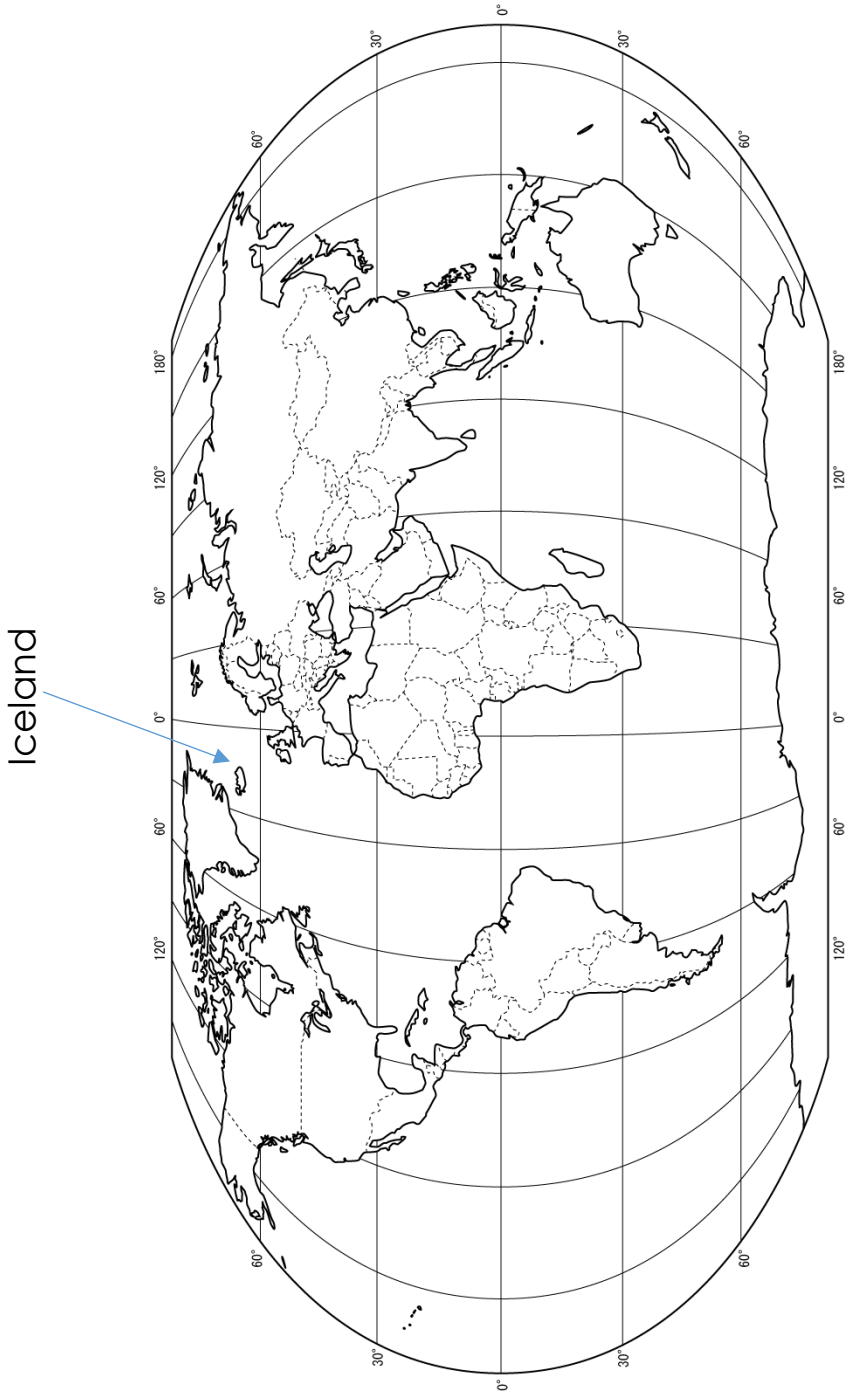

B6. I can identify the Arctic Circle, Amazon Rainforest and the Sahara Desert on a world map

- On the map, circle and label the Arctic Circle, Amazon Rainforest and the Sahara Desert.